2-D AND 3-D SHAPES

Name: _____ **Date:** __/__/_____ **Score**_____

WORKSHEET

Instructions: Circle the flat shape that is related to the solid shape in each row.

(1)

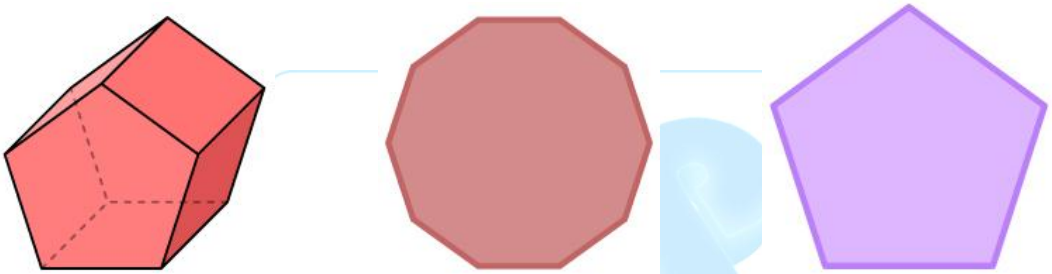

(2)

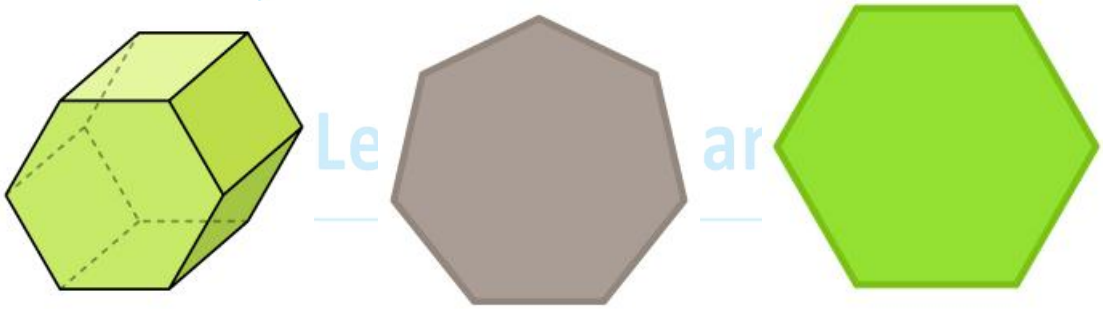

(3)

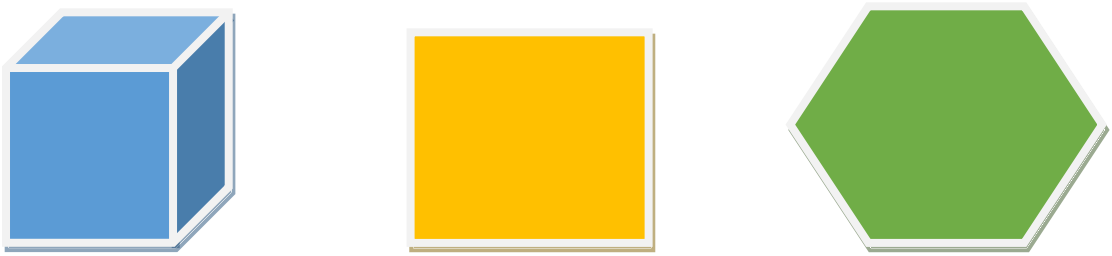

(4) 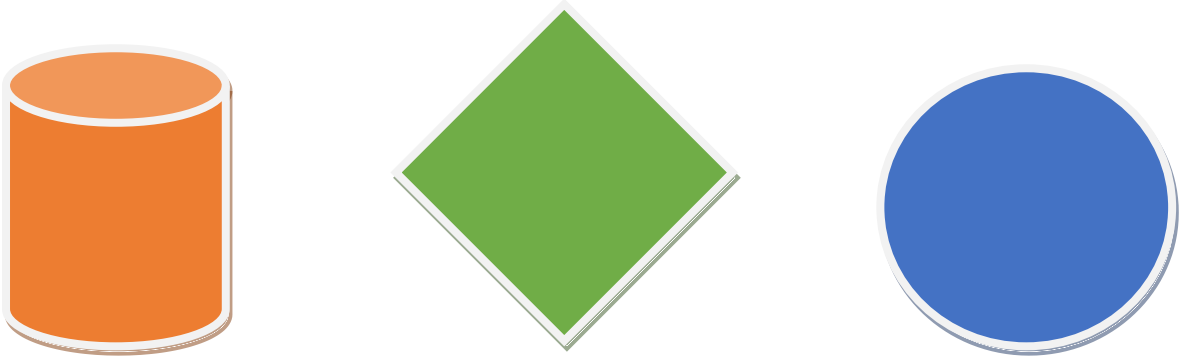

(5) 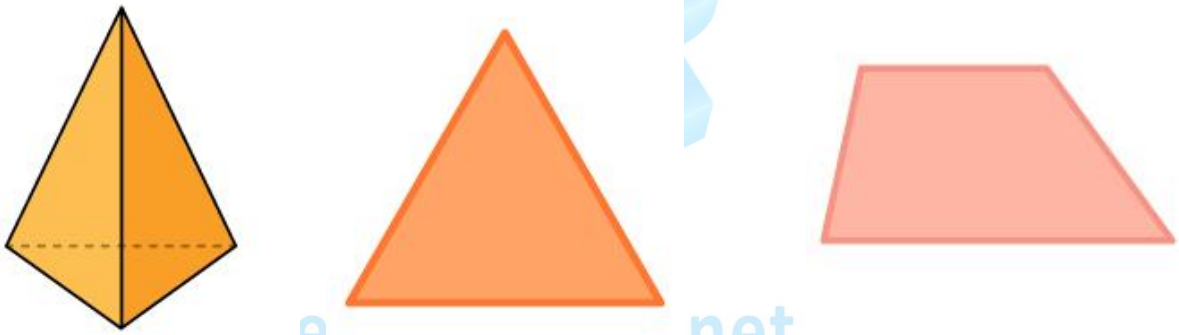